ADIM ADIM KODLAMA

8

Algoritma ve Dikkat Geliştirme Etkinliği

Seviye 1

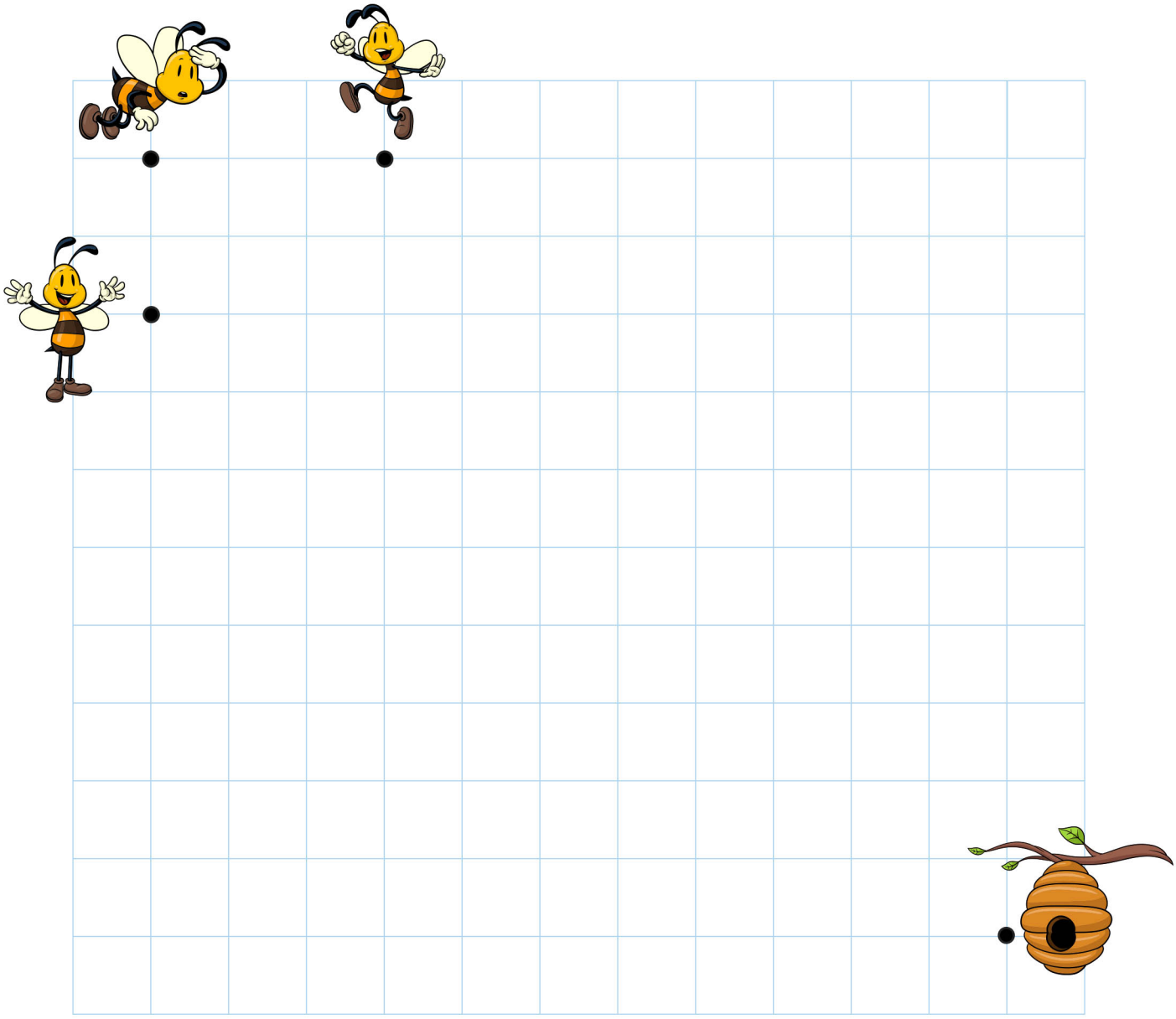

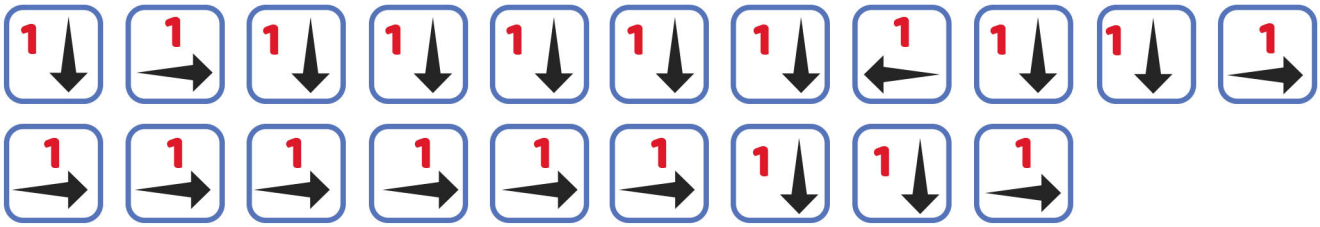

Kodlama yönergelerini takip ederek kovana ulaşabilecek arı hangisidir?

©mebders.com

ADIM ADIM KODLAMA

Algoritma ve Dikkat Geliştirme Etkinliği

Nasıl yapılır ?

İki kutu yukarı

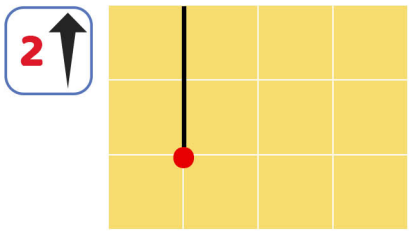

Bir kutu aşağı

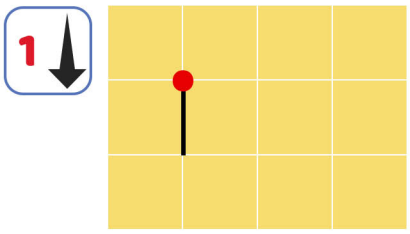

İki kutu sağa

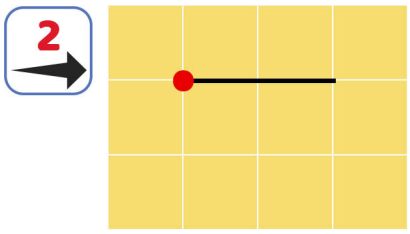

Bir kutu sola

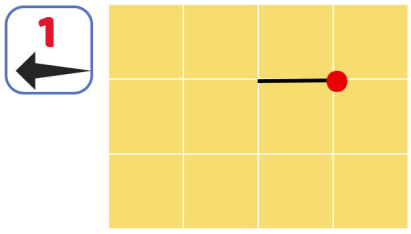

İki kutu aşağı sağa çapraz

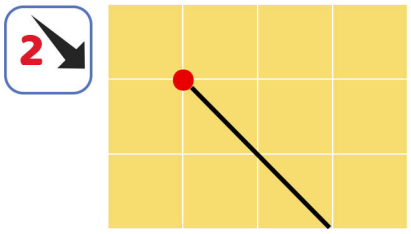

Bir kutu yukarı sağa çapraz

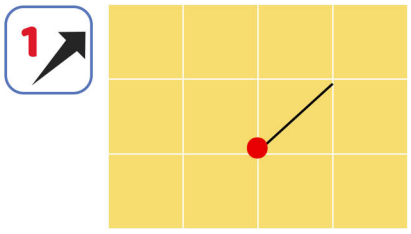

Bir kutu yukarı sonra 2 kutu sağa

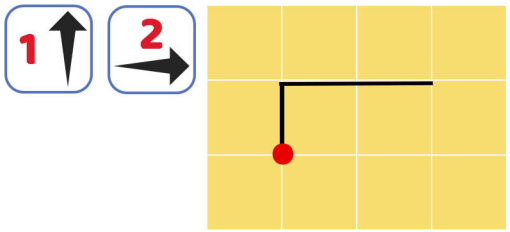

İki kutu aşağı sağa çapraz, sonra iki kutu sağa

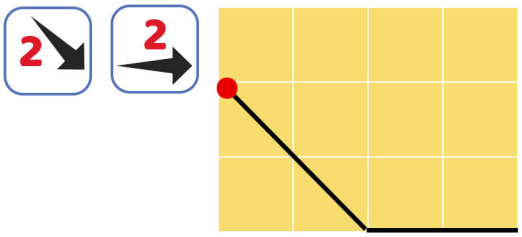

©mebders.com